Name _____ Date _____ Per ____

PRACTICE: Filling & Wrapping *Rectangular Prisms Nets and Surface Area*

Directions: Match the net with its correct 3-dimensional rectangular prism. Write the letter on the blank next to each rectangular prism's number. Then, find the surface area. Don't forget to label your answer.

_____ 1.

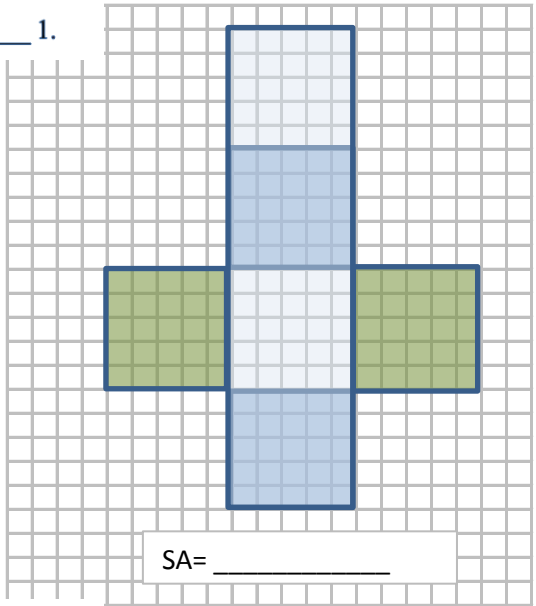

SA= _____

_____ 2.

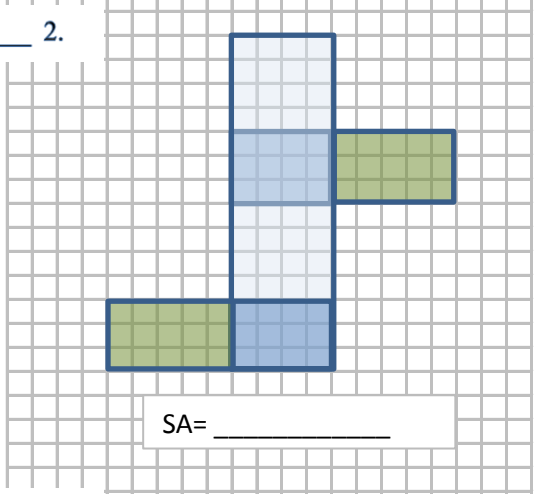

SA= _____

_____ 3.

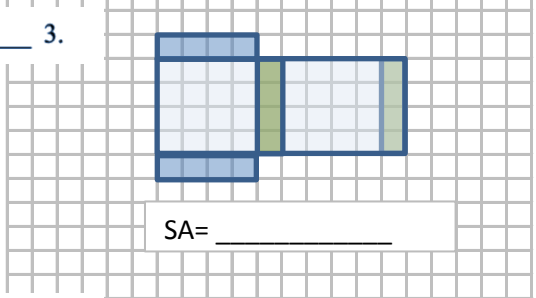

SA= _____

_____ 4.

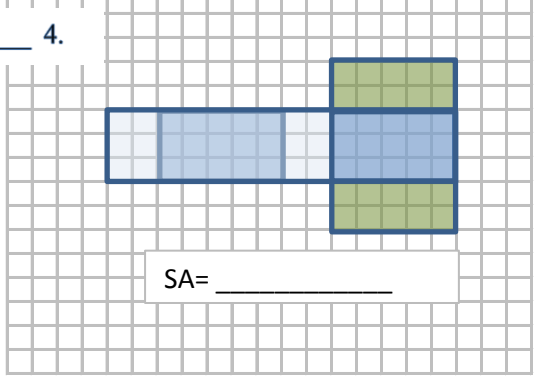

SA= _____

A.

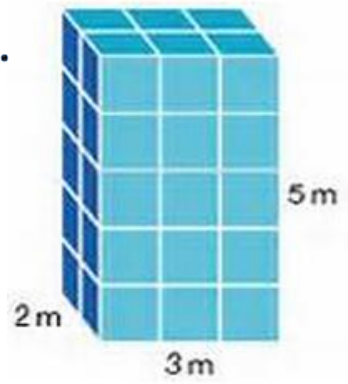

B.

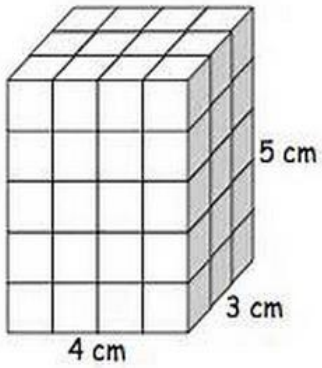

C.

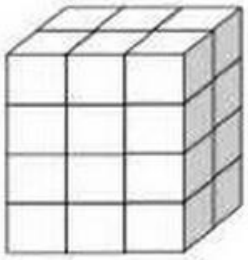

D.

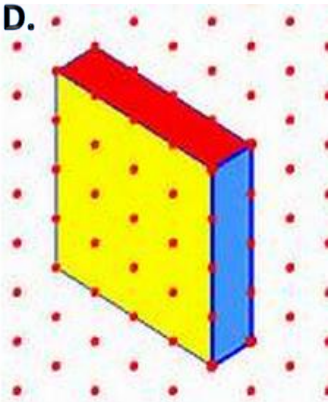

E.

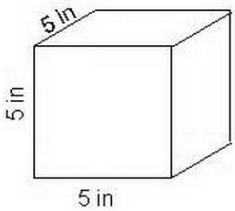

F.

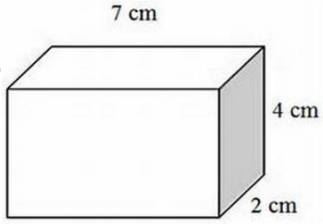

G.

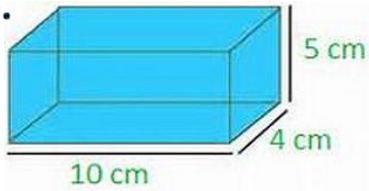

H.

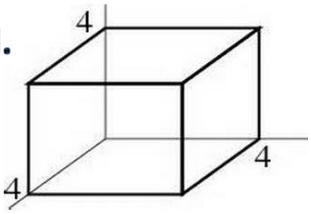